NAME _____ DATE _____

SUBTRACTION WORD PROBLEMS

Solve using simple math drawings to show how to solve with addition and subtraction. Label the number bond and write a statement.

1) There are 9 computers in a hall.

3 computers are not working. How many computers.

Are in good condition?

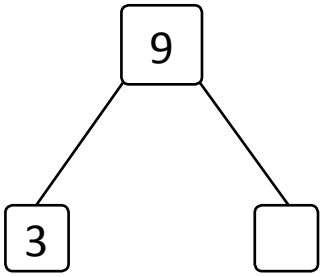

(Not working)

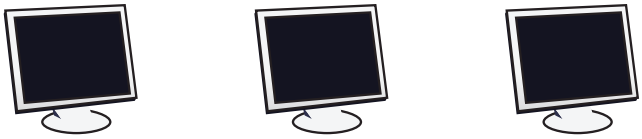

(Good condition)

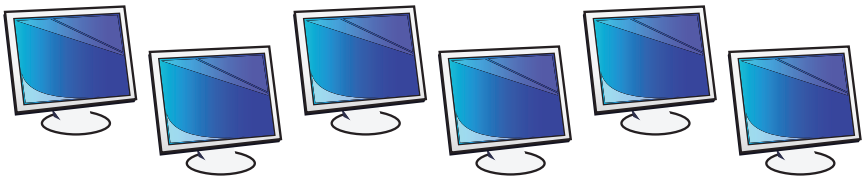

3 + ☐ = 9

9 − 3 = ☐

There are ___ computers are in good condition.

---

2) There are 6 glasses in a tray.

3 glasses are filled with coffee.

The rest of the glasses are empty.

How many glasses are with empty?

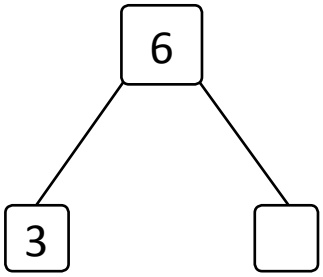

(Filled with coffee)

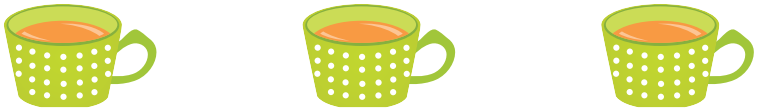

(Empty glasses)

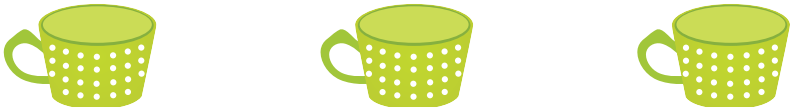

3 + ☐ = 6

6 − 3 = ☐

Number of empty glasses ___.

edubuzzkids.com © 2013. All Rights Reserved.